MODIS Direct Broadcast Data for Enhanced Forecasting and Real-time Environmental Decision Making

Lab 2 - MODIS Applications

Kathleen Strabala 8 July 2009 South Africa

Table 1: MODIS Channel Number, Wavelength (µm), and Primary Application

Reflective Bands			Emissive Bands		
1,2	0.645, 0.865	land/cld boundaries	20-23	3.750(2), 3.959, 4.050	sfc/cld temperature
3,4	0.470, 0.555	land/cld properties	24,25	4.465, 4.515	atm temperature
5-7	1.24, 1.64, 2.13 "		27,28	6.715, 7.325	water vapor
8-10	0.415, 0.443, 0.490	ocean color/chlorophyll	29	8.55	sfc/cld temperature
11-13	0.531, 0.565, 0.653	"	30	9.73	ozone
14-16	0.681, 0.75, 0.865	"	31,32	11.03, 12.02	sfc/cld temperature
17-19	0.905, 0.936, 0.940	atm water vapor	33-34	13.335, 13.635,	cld top properties
26	1.375	cirrus clouds	35-36	13.935, 14.235	cld top properties

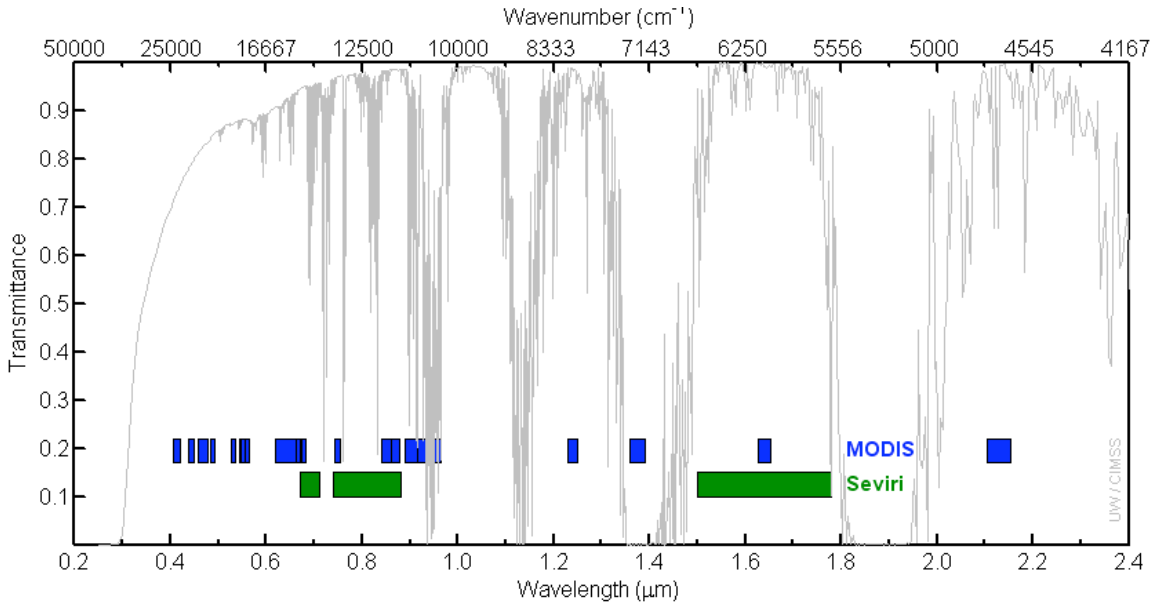

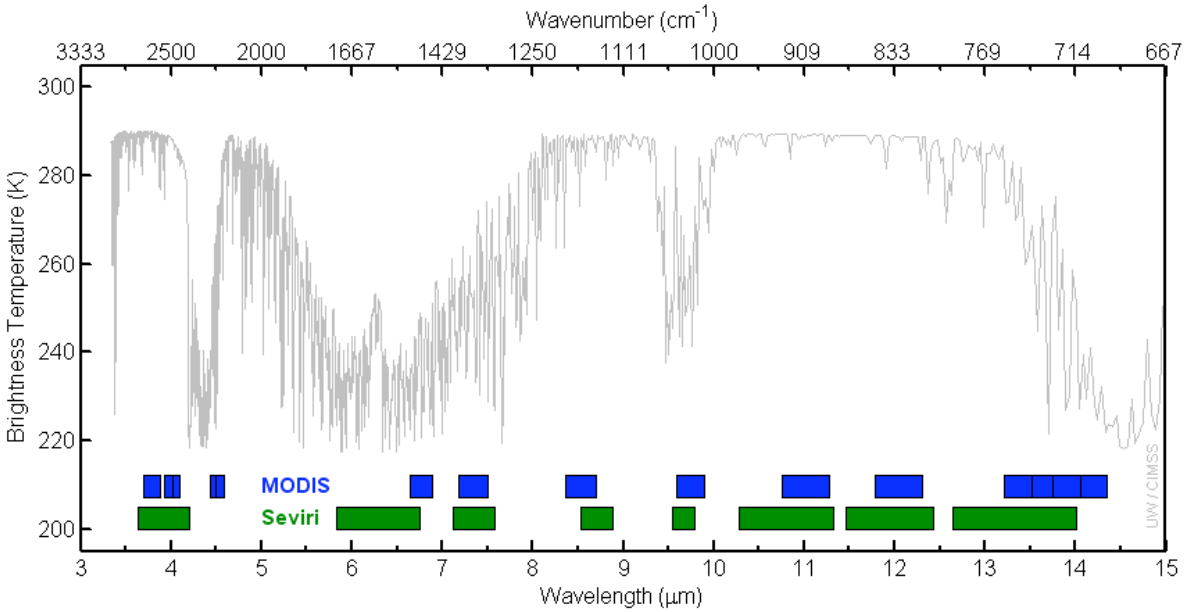

Figure 1: MODIS and SEVIRI bandwidths with reference spectra from a standard atmosphere.

Table 2: SEVIRI Channel Number, Wavelength (µm), and Primary Application

Reflective Bands		
1,2	**0.635, 0.81**	**land/cld boundaries**
3	**1.64**	**land/cld properties**
Emissive Bands		
4	**3.92**	**sfc/cld temp, fires**
5, 6	**6.25, 7.35**	**water vapor**
7	**8.70**	**sfc/cld temp**
8	**9.66**	**ozone**
9,10	**10.8, 12.00**	**sfc/cld temp**
11	**13.4**	**cld top properties**

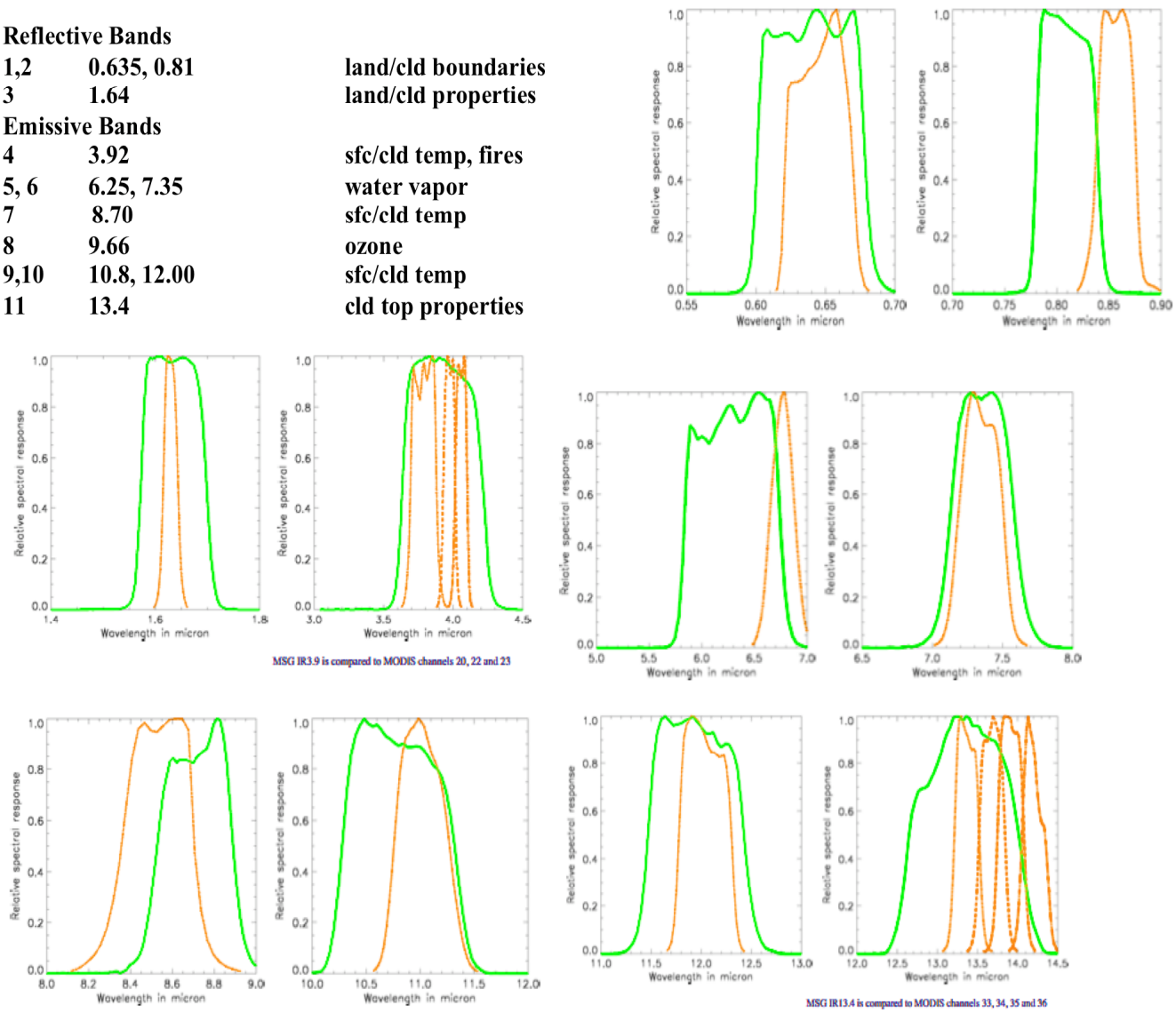

Figure 2: MODIS (orange) and SEVIRI (green) Spectral Response Functions (SRF).

Exercise 1 – Using MODIS for nighttime fog detection

1a)

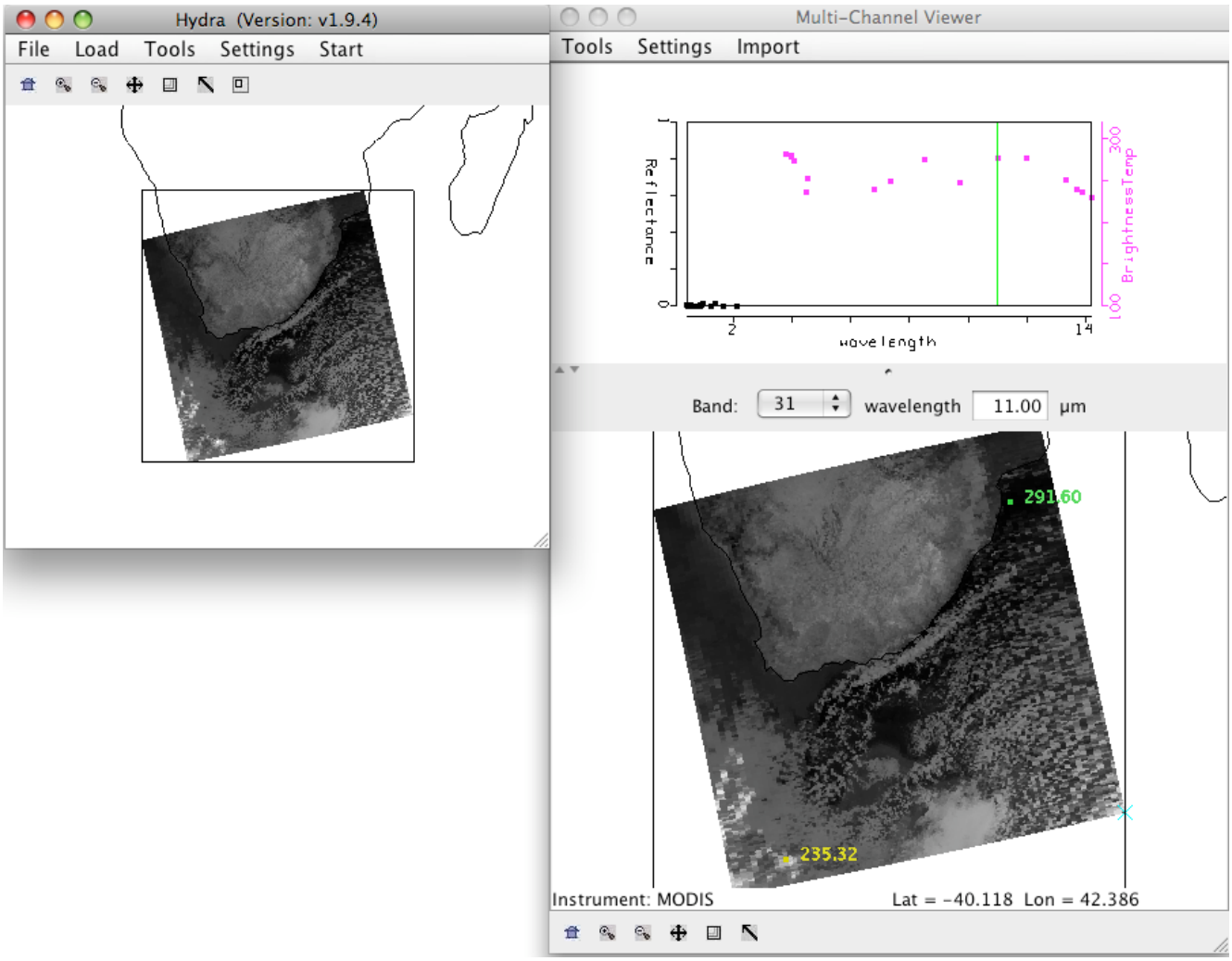

Figure 3: Terra MODIS scene from 27 July 2005, 21:05 UTC, as displayed in HYDRA.

. Load the Terra MODIS image from 27 July 2005, 21:05 UTC, (MOD021KM.A2005208.2105.005.2009156230628.hdf) into HYDRA and open the ***Multi-Channel Viewer*** as shown in Figure 3.

b). Is this a day or a night granule? How can you tell?

c)

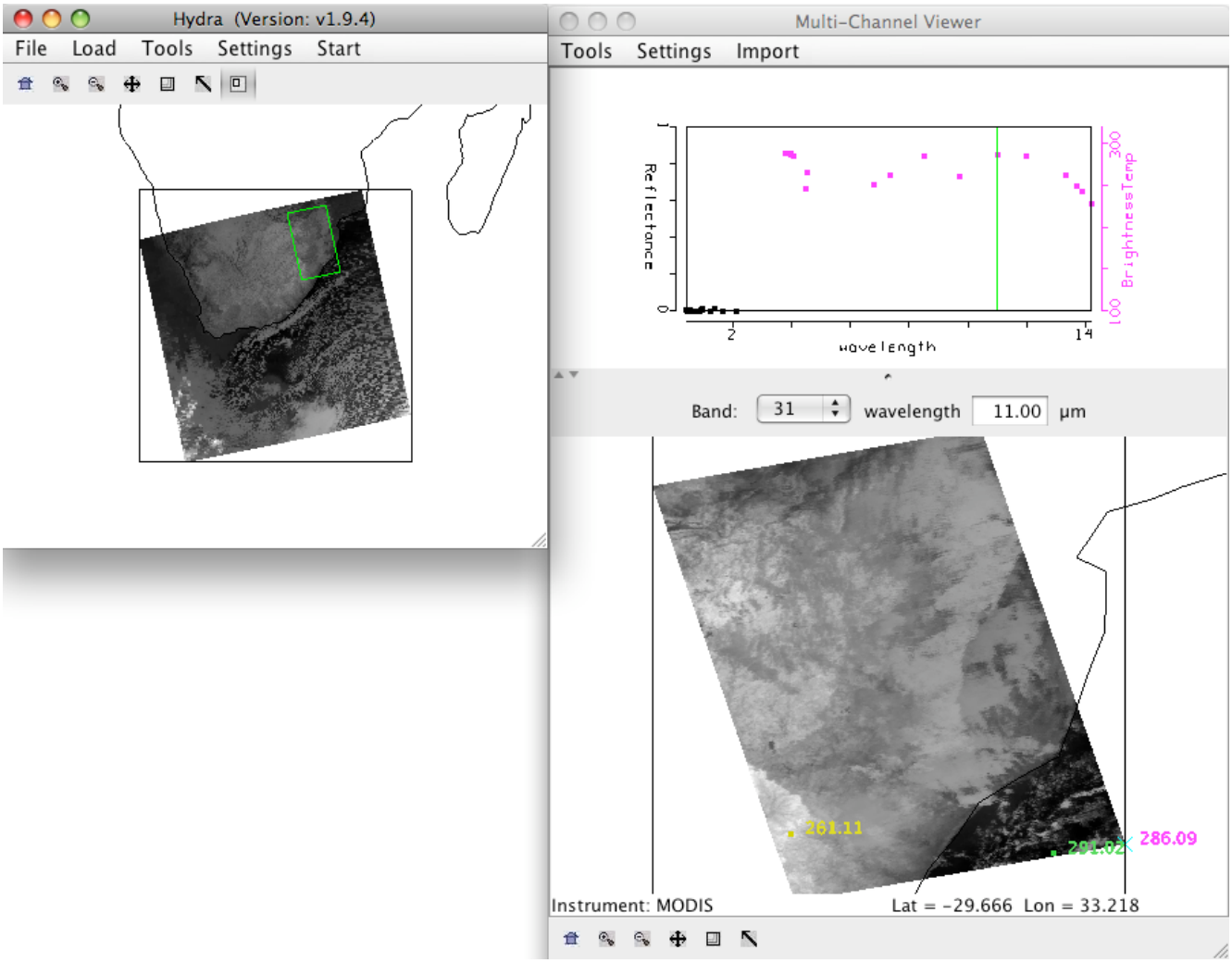

Figure 4: 1 km resolution data displayed in the Multi-Channel Viewer window for the examination of the fog detection capabilities of MODIS data.

. Display the data at full resolution by selecting a subset of the data displayed in the HYDRA window (right most icon in toolbar in the HYDRA main window). The 1 km resolution data will appear in the Multi-Channel Viewer window. Select a region covering the Northeast portion of the scene (see Figure 4).

d). Look at this scene quickly in the Infrared bands (20-36). Try to identify where the clouds are in the scene.

e). Start the Channel Combination Tool (***Tools->Linear Combinations***). Compute a brightness temperature difference (BTDIF) image of band 20 (3.80 micron) – band 31 (11.0 micron). Describe your results. What is the range of data values over the scene?

f). Create single band image of Band 31 (11.0 micron) by using the Channel Combination Tool. Choose one band in the first red box, then select the blank space for the mathematical operator, and then ***Compute***.

g). Now create a scatter diagram of [band 20 (3.8 micron) – band 31 (11.0 micron)] versus band 31 (11 micron) by selecting the ***XAxis*** button on the band 31 image and the ***YAxis*** button on the band 20 – band 31 image. Once you have done this, the ***Scatter*** button becomes active in the Linear Combinations Tool window and you should click on it. A new window will appear containing the scatter diagram.

h)

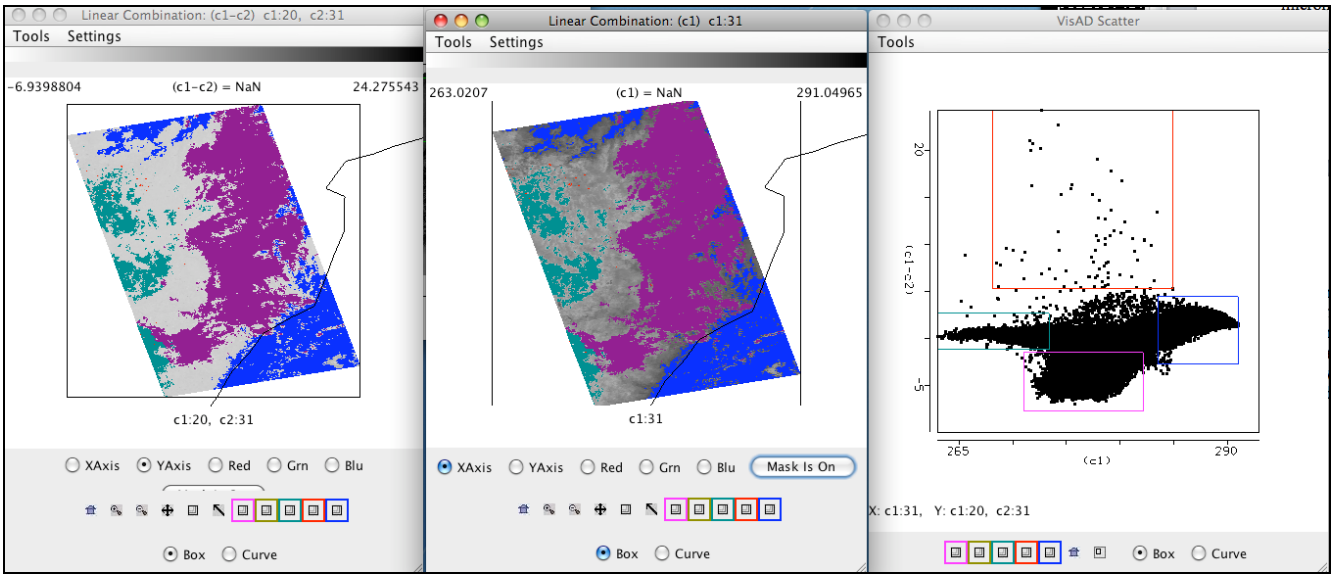

Figure 5: Scatter diagram (right panel) of MODIS band 31 - band 20 (left panel) and band 31 (middle panel) brightness temperatures from 27 July 2005.

. Examine the scatter diagram closely. Map the different patterns of the diagram to where they are located in the X and Y images by selecting ***Box*** or ***Curve*** buttons in the scatter diagram and then outlining a region (See Figure 5). You can map more than one region by choosing a different color from the selection at the bottom of the window. You can turn the mask off and on using the toggle button (***Mask is On***) at the right hand side of the [band 20 (3.8 micron) – band 31 (11.0 micron)] and band 31 (11.0 micron) image windows.

i). Identify the different regions in the scatter diagram. There is a 30 C difference over this small area. Can you give some reasons for the difference in brightness temperatures between these two "window" regions (small amount of atmospheric absorption).

j). The purple region seen in Figure 5 outlines the low cloud/fog region. Can you find a threshold that you could use to automatically identify regions of low cloud/fog.

k). What are the advantages and disadvantages of using the polar orbiter data and geostationary satellite data. How do they complement each other?

l). Would this technique work if applied during the day?

Exercise 2 – Using MODIS to identify potentially severe thunderstorms

2a)

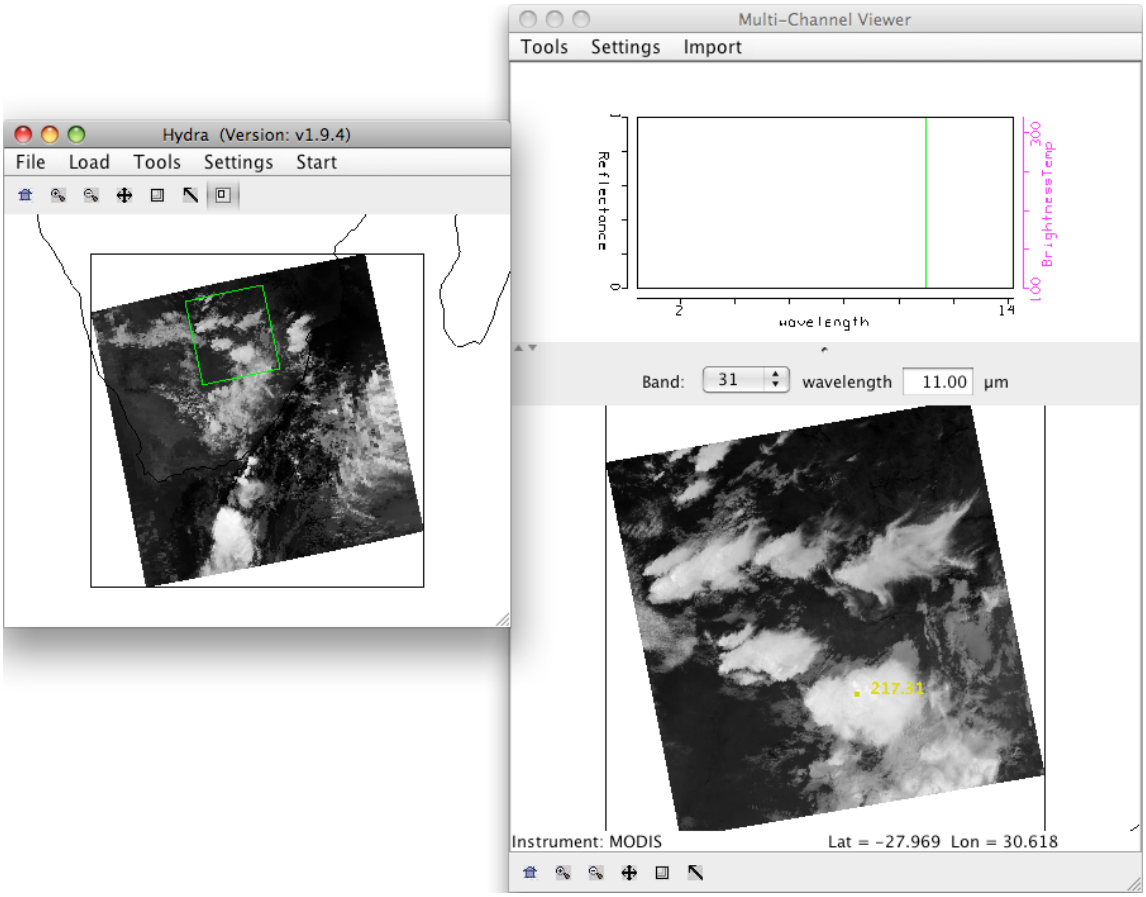

Figure 8: MODIS data from 5 May 2009 as displayed in HYDRA.

. Load the Aqua MODIS data from 5 May 2009, 20:55 UTC into HYDRA (MOD021KM.A2009125.2055.005.2009126081635.hdf). Start the Multi-Channel Viewer, and select a small portion of the scene as shown in Figure 8.

b). Using the pointer, click on warm portions of the scene (dark parts), and watch the brightness temperature pattern in the upper panel of the Multi-Channel Viewer. Now select very cold portions of the scene. Describe the differences in the patterns. Can you explain why the temperatures are not always the same for every band in every Field-Of-View (FOV) in the image?

c)

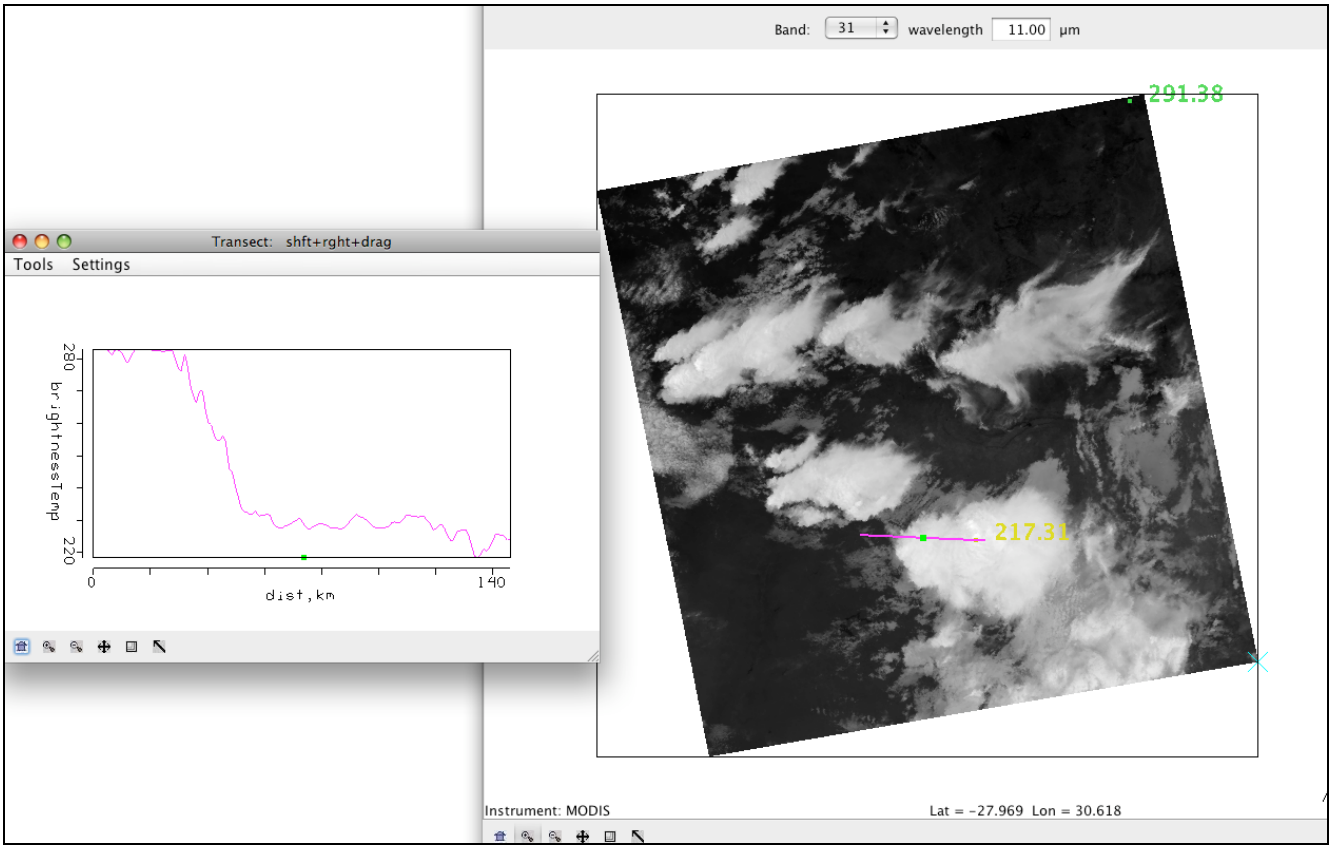

Figure 9: Transect of band 31 (11 micron) brightness temperatures over a scene going from warm to very cold.

. Create a transect from a warm to a cold portion of the scene as shown in Figure 9 (***Tools->Transect*** then ***shift+right click+drag***). Open up another Multi-Channel Viewer and display band 33 (13.35 microns). Choose ***Tools->Transect*** from this new Viewer. A new line will appear in the transect overlaying the band 31 brightness temperatures along with the band 33 temperatures. How do the temperatures compare? Now change band 33 to band 34 (13.72 microns), then band 35 (13.91 microns) and finally band 36 (14.20). How do the temperatures compare as you go to longer and longer wavelengths? What is the range of values in band 36 compared to band 31? Why do the values differ? How could this information be used to say something about clouds and the atmosphere?

d). Overlay the MODIS Cloud Product that matches this time period (***Load->Local Data*** MOD06_L2.A2009125.2055.005.2009128030024.hdf). The Cloud Phase window will open, and the cloud phase product will overlay the image. You can toggle it off and on. Now overlay the cloud top pressure on the image (***Variables->Cloud Top Pressure***). Why is this information important? Now overlay the cloud top temperatures on the image (***Variables->Cloud Top Temperatures).*** How could the cloud top temperatures and cloud phase be used together to determine the potential for aircraft icing?

e)

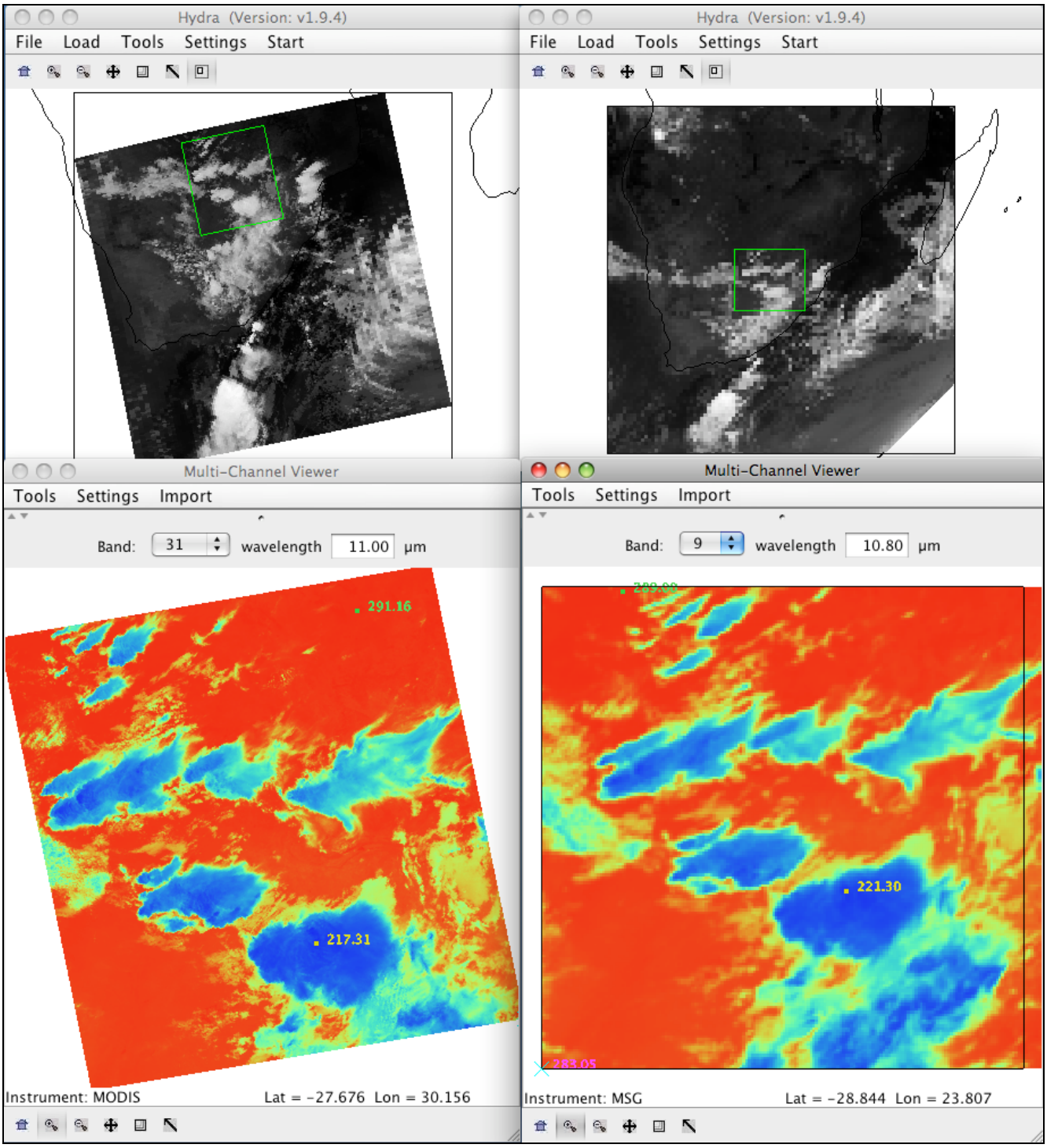

Figure 10: MODIS and SEVIRI 11 micron imagery from ~21:00 UTC on 5 May 2009.

. Chose ***File->New*** to start a new HYDRA session. Load the SEVIRI area that most closely matches the time of the MODIS overpass into this new HYDRA window (***Load->AREA*** SEVIRI_2009125_2100.area). Start a new Multi-Channel Viewer and chose a region in the SEVIRI that most closely matches the region selected in the MODIS image (See Figure 10).

f). Compare the range of temperatures across the scene using the 11 micron data (MODIS band 31, SEVIRI band 9). Now set the range of data (***Settings->Set Color Range***) from 215.0 to 295.0 for both instruments in the Multi-Channel Viewers and set the color scale to color (***Settings->Set Color Scale->color***). How do the temperatures compare. Compare the detail in each instrument scene.

There are several signatures in the MODIS data that point to strong updrafts and the potential for severe weather such as hail, strong winds and heavy rain. Although you need to gather a full suite of meteorological data to be more certain, including radar, surface and radiosonde information, there are features in this scene that have been shown to accompany severe weather. Look closely at the tops of the very cold thunderstorms in the scene. Zoom in on different clouds. You will notice variations even in the cold tops and obvious points of coldest tops within the cells. These are regions associated with strong updrafts (overshooting tops). They are often times the strongest parts of the storm. Compare the appearance of these tops between MODIS and SEVIRI. How could these instruments compliment each other in this case? Now load MODIS band 27 (6.78 micron), and set the color scale back to ***Inverse Gray***. Can you see these cold "overshooting tops" in this image? Note the wavy patterns to the east of some of these tops. These are gravity waves that are initiated by the strong convection. They are another indicator of strong storms. Finally, strong updrafts are often associated with strong downdrafts. They appear as dark (warmer) areas surrounding these cold cloud tops. Compare the detail of the water vapor bands to SEVIRI band 5 (6.20 micron).

Exercise 3 – Using MODIS to estimate aerosol optical depth.

3a)

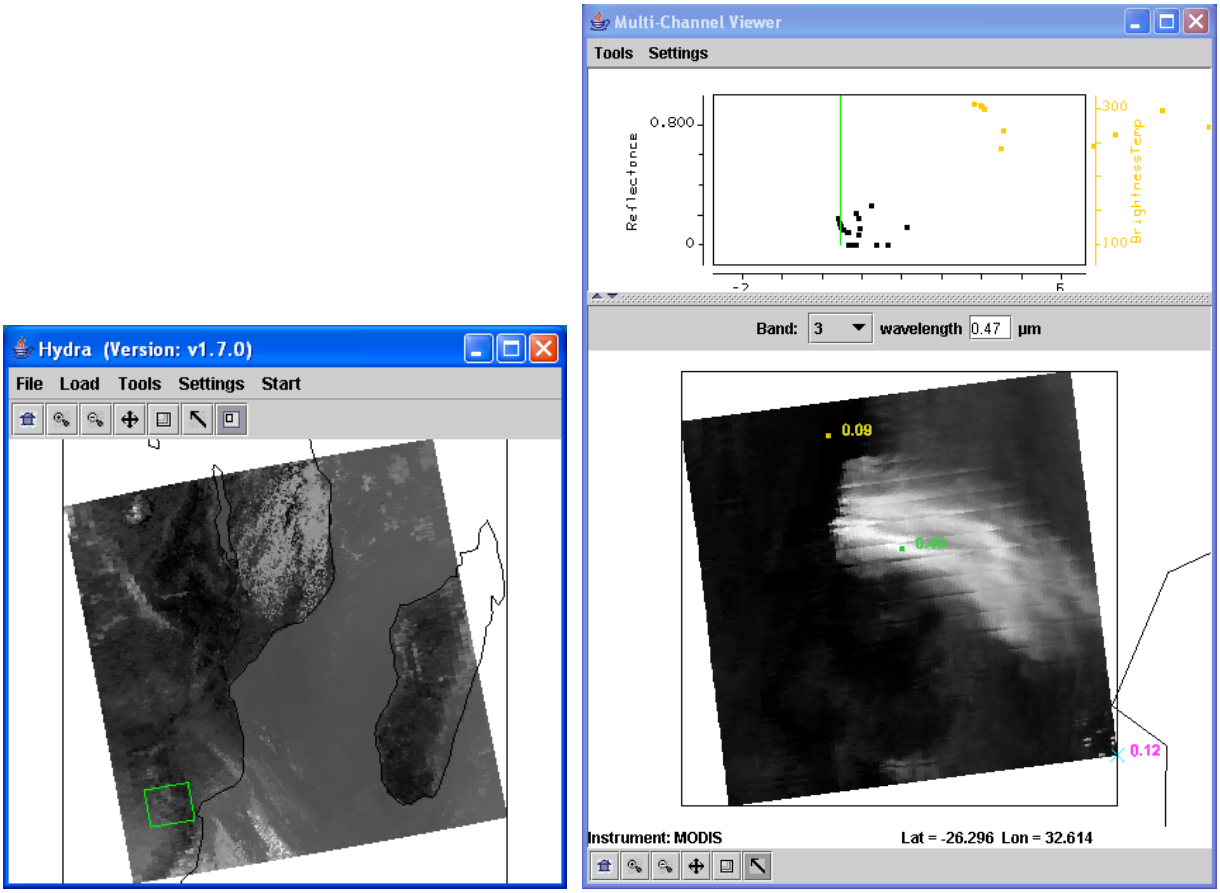

. Load into hydra the local Aqua MODIS file from 20 August 2003 covering Southeastern Africa and Madagascar, MYD021KM.A2003232.1110.004.2004148203517.hdf. Start the Multi-Channel Viewer, and then select the small region displayed in Figure 11.

Figure 11. Main hydra window with a selection of the image from Aqua MODIS on 20 August 2003 at 11:10 UTC (left) and high resolution band 3 (.45 μm) reflectance image in the Multi-Channel Viewer (right).

Examine the scene in visible bands Band 1 (.68 μm), Band 3 (0.47 μm) and Band 7 (2.13 μm) and thermal bands Band 20 (3.80 μm), Band 21 (3.99 μm), and Band 31 (11 μm). Note the range of values in the visible and IR bands. What bands have the highest reflectances? Which bands have the highest brightness temperatures?

b.) Create an rgb of the full scene (***Tools->rgb->Compute***). Can you identify the aerosols in this image?

c.) Open the Linear Combinations Window and create single images of Band 1 (.68 μm), Band 3 (0.47 μm) and Band 7 (2.13 μm). Change the color scale to ***gray*** and enhance the images. Now create a scatter diagram of Band 3 (0.47 μm) on the X-axis and Band 7 (2.13 μm) on the Y-axis.

d.) Examine the smoke plume by selecting regions of the plume in the image to see where the points lie on the scatter diagram. In which band is the smoke signal stronger?

e.) Now do the same for Band 1 (.68 μm) and Band 7 (2.13 μm). How does this compare with the Band 3 (.47 μm) and Band 7 (2.13 μm) results?

f.) The MODIS aerosol algorithm utilizes a look up table to get an initial estimate of the aerosol optical thickness τ_λ over land, based upon the measured reflectances and the surface reflectance. This relationship can also be approximated by:

$$\tau_{.68} \approx (r_{.68} - .50*r_{2.1})$$
$$\tau_{.47} \approx (r_{.47} - .25*r_{2.1})$$

What is the purpose of subtracting out the reflectances in Band 7 (2.13 μm)?

g.) Now use the Channel Combinations Tool to create approximate $\tau_{.68}$ and $\tau_{.47}$ images. Create an image of Band 1 (.68 μm) - .50 * Band 7 (2.13 μm). Use the White box in front of the Green band selector to type in the constant. Do the same for Band 3 (.47 μm) - .25 * Band 7 (2.13 μm).

h.) How do the $\tau_{.68}$ and $\tau_{.47}$ values compare? What are some causes for the differences?

Exercise 4 – Using MODIS for determining cloud phase, atmospheric turbulence and areas of snow cover.

a)

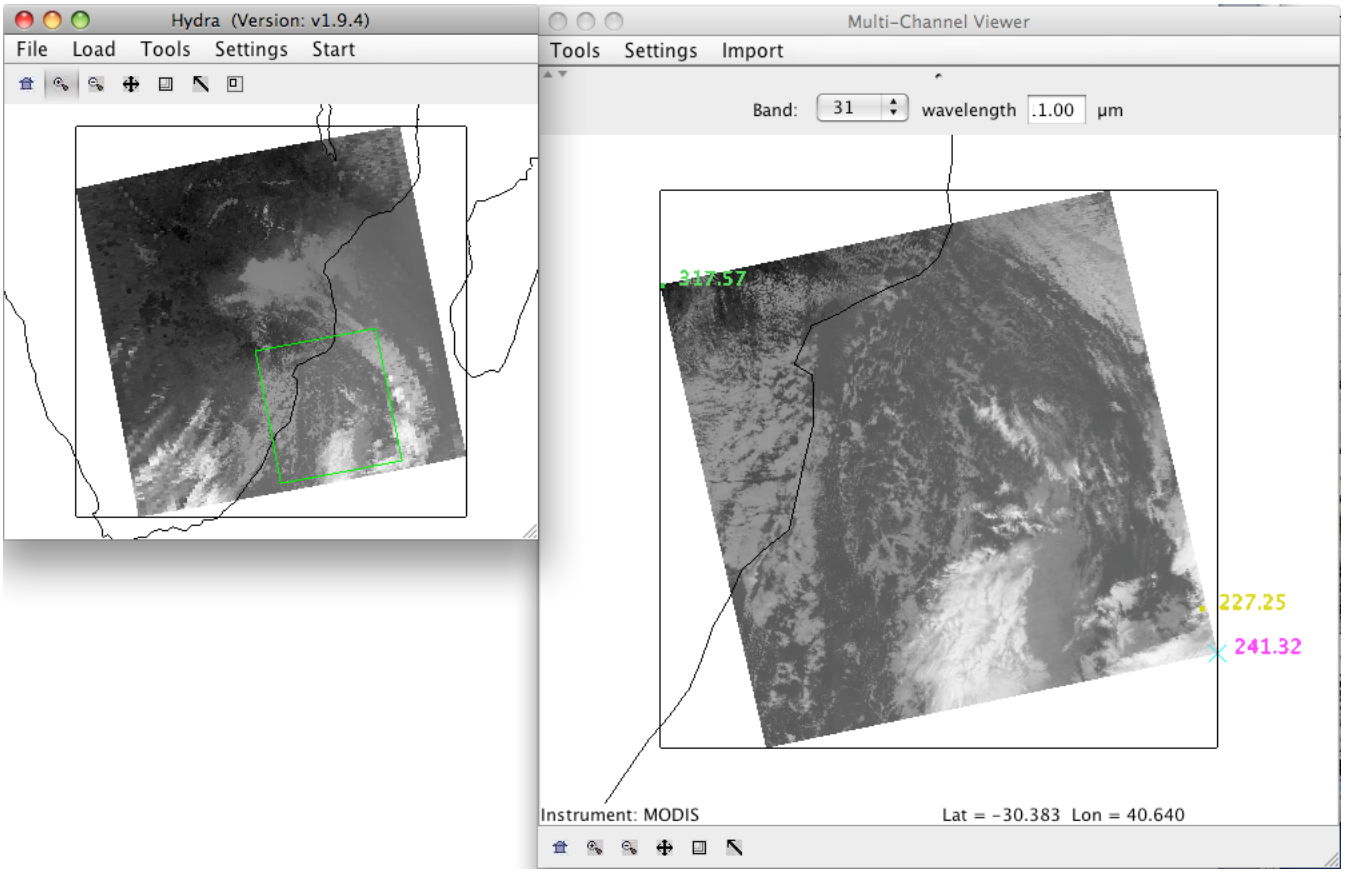

Figure 12: Aqua MODIS image of band 31 (11 micron) brightness temperatures from 21 September 2008, 11:45 UTC.

. Load the 1 km Aqua MODIS file from 21 September 2008, 11:45 UTC (MYD021KM.A2008265.1145.005.2009167200228.hdf) into HYDRA. Open up a Multi-Channel Viewer. Select the region show in Figure 12 to view at full resolution.

b). Identify the ice and the water clouds in the image. Use the reflectances in bands 1 (.65 microns) and band 7 (2.13 microns) and the brightness temperatures in the window channels band 20 (3.80 microns) and band 31 (11 microns). Remember in band 7 (2.13 microns) ice and ice cloud absorb radiation, and in band 20 (3.8 micron) during the day, the brightness temperatures are contaminated by the inclusion of some solar reflection by water clouds. Why is this information important? Overlay the MODIS cloud product on this scene (***Load->Local Data->***MYD06_L2.A2008265.1145.005.2008266091110.hdf). How does the cloud phase product compare with your observations?

c). Now change to band 27 (6.78 microns). Can you see the water cloud in this image? There is a strong trough (dark curve) that can be seen in this band. The dark and light patterns represent a topography in that the dark areas are warmer, representing a layer lower in the atmosphere, and the bright areas with more moisture representing a layer higher in the atmosphere. Areas of strong gradients often times represent jet stream rising and sinking ageostrophic motion patterns. These patterns are sometimes correlated with atmospheric turbulence, and the strength of the gradient. Draw

a transect through some of the strongest brightness temperature gradients in band 27 (6.78 microns). How large are the gradients? Now draw a transect across the wavy pattern seen along the coast. What kind of brightness temperature differences do you see in the waves? Based upon your observations, where would you expect the strongest atmospheric turbulence to be?

d)

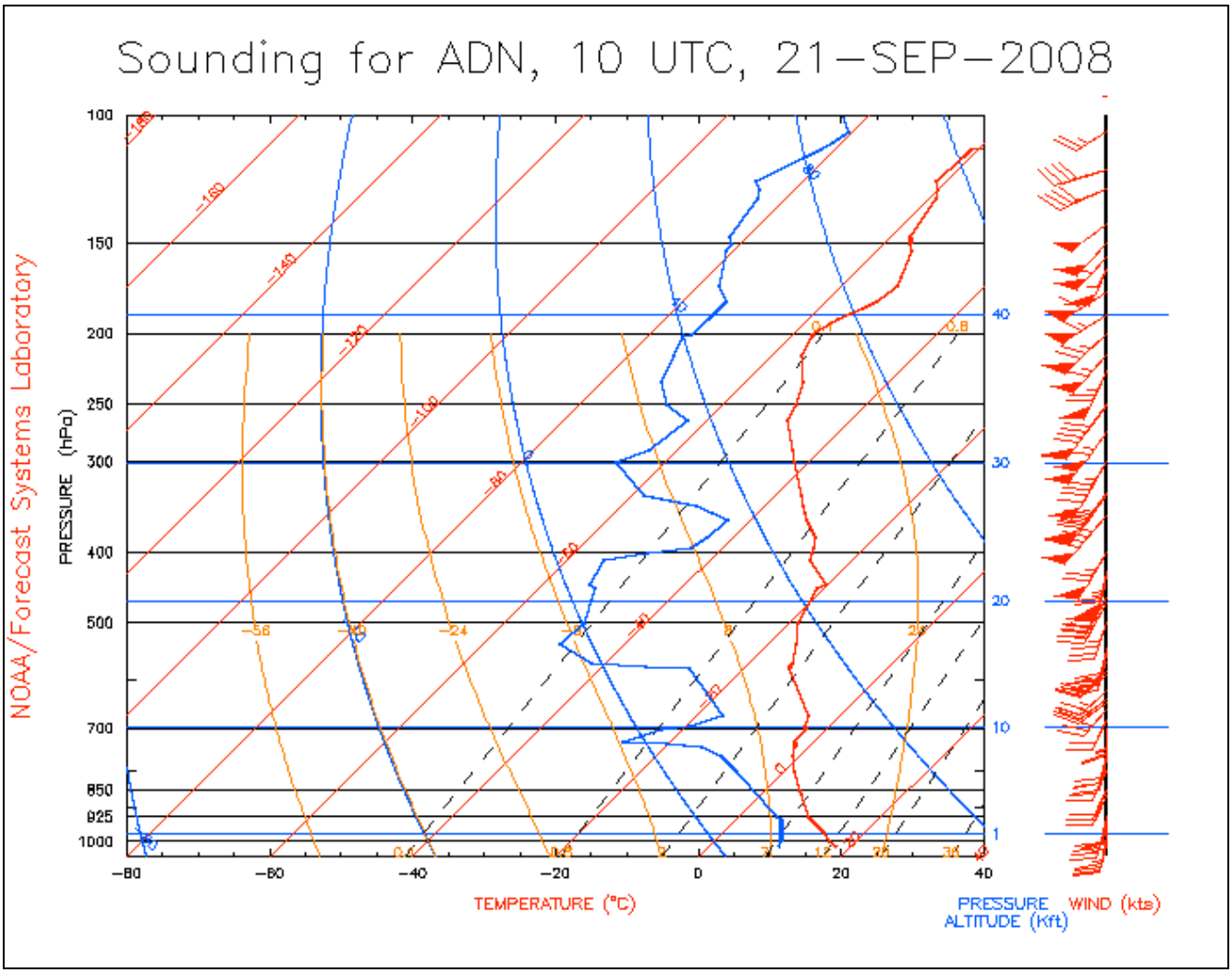

. Look at the Skew-T thermodynamic diagram from a ballon sounding launched from Durban (along the coast in the image) at 10 UTC in Figure 13. This gives a vertical depiction of the atmosphere from this location at this time. The red line is the temperature profile, the blue line is the dewpoint vertical temperature. Pressure levels are giving along the Y axis on the left and in kilo-feet in blue on the right. Wind barbs showing the direction and speed of the wind at each level is provided in red. One wind flag=50 knots (1 knot = .51 m/s), one barb = 10 knots and one half barb = 5 knots. What is the approximate level of the jet stream in this image. If the strongest turbulence is often reported just below this level, what height would you expect the maximum atmosphere turbulence to be located?

Figure 13: Vertical profile of the temperature, moisture and wind speed as determined from a balloon sounding from Durban, South Africa, 21 September 2008, 10 UTC.

e)

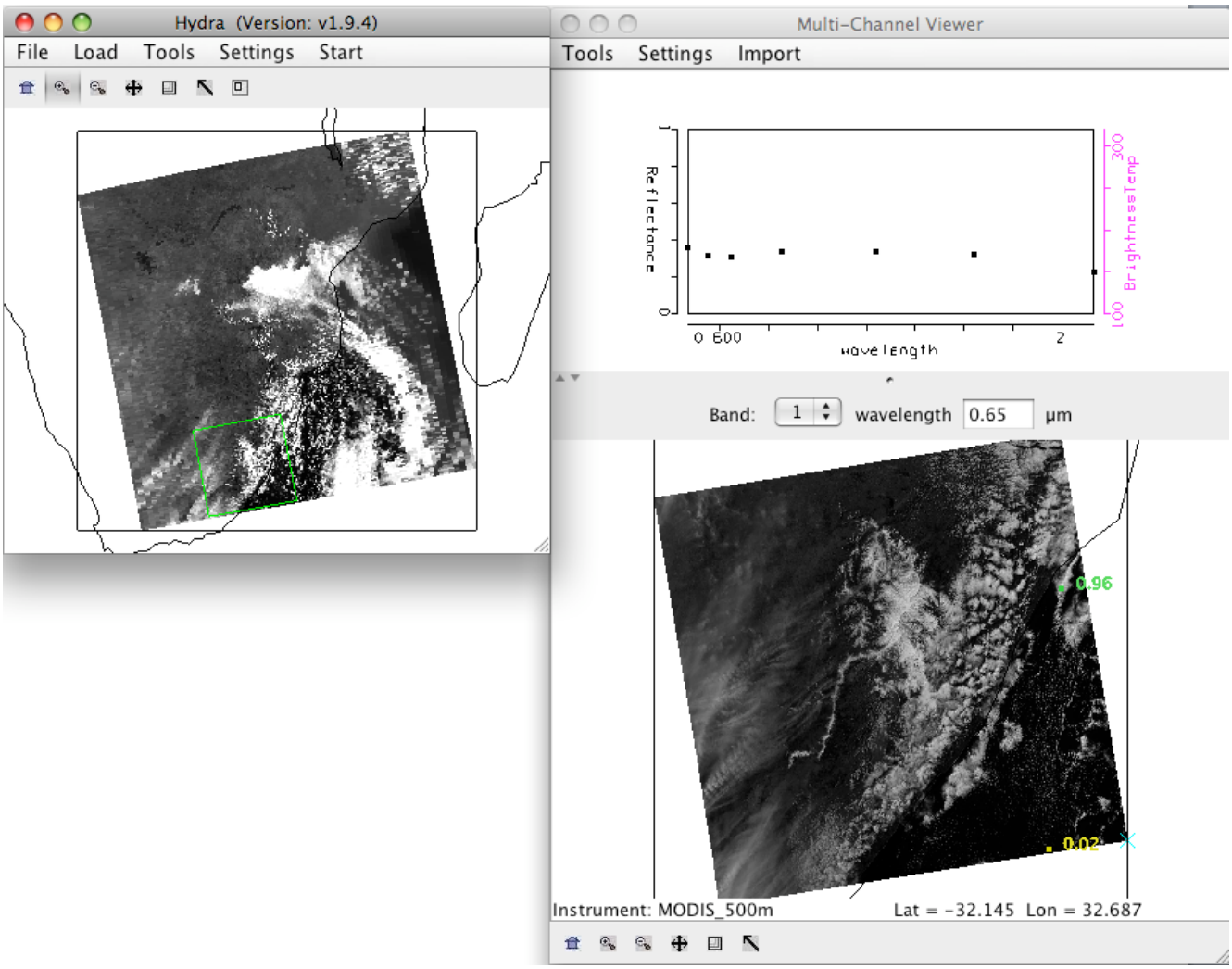

Figure 14: Screen capture of the HYDRA display of a 500m Aqua scene from 21 September 2008.

. Now close HYDRA and restart. Load in the Aqua MODIS 500 m file from this same time period (MYD02HKM.A2008265.1145.005.2009167200228.hdf). Open a Multi-Channel Viewer and select a small region as shown in Figure 14.

f). Examine the reflectances in band 1 (.65 microns) and band 7 (2.13 microns). Given what you learned by looking at the 1 km visible and thermal bands, what might you guess is the very dark region over land in the band 7 data?

g). Compute the Normalized Difference Snow Index (NDSI) using the ***Linear Combination Tool***. The equation is [band 4 (.56 microns) – band 7 (2.13 microns) / band 4 (.56 microns) + band 7 (2.13 microns)]. What threshold would you use to define snow/no snow (set the color scale to ***Color***, and then use ***Settings->Set Color Range*** to choose your threshold)? Are there any places that this technique might fail?

Exercise 5 - Introduction to DBCRAS - Numerical Weather Prediction (NWP) using McIDAS-V

The Direct Broadcast CIMSS Regional Assimilation System (DBCRAS) NWP model is freely distributed software, globally configurable and uses MODIS direct broadcast cloud and water vapor products (MOD06 and MOD07) to improve the depiction of cloud and moisture in the model. To download the model, go to this web page: http://cimss.ssec.wisc.edu/imapp/dbcras_v1.0.shtml. The output is 72 hour forecasts at 3 hour intervals of standard meteorological products including temperature, moisture (dewpoint, humidity), winds (speed and direction) and precipitation. Unique to DBCRAS, is output forecast satellite imagery that includes 6.7 micron (water vapor) and 11 micron (window channel) brightness temperatures. This exercise will give the user an introduction into how this model could be useful in assisting in the prediction of environmental hazards.

5a)

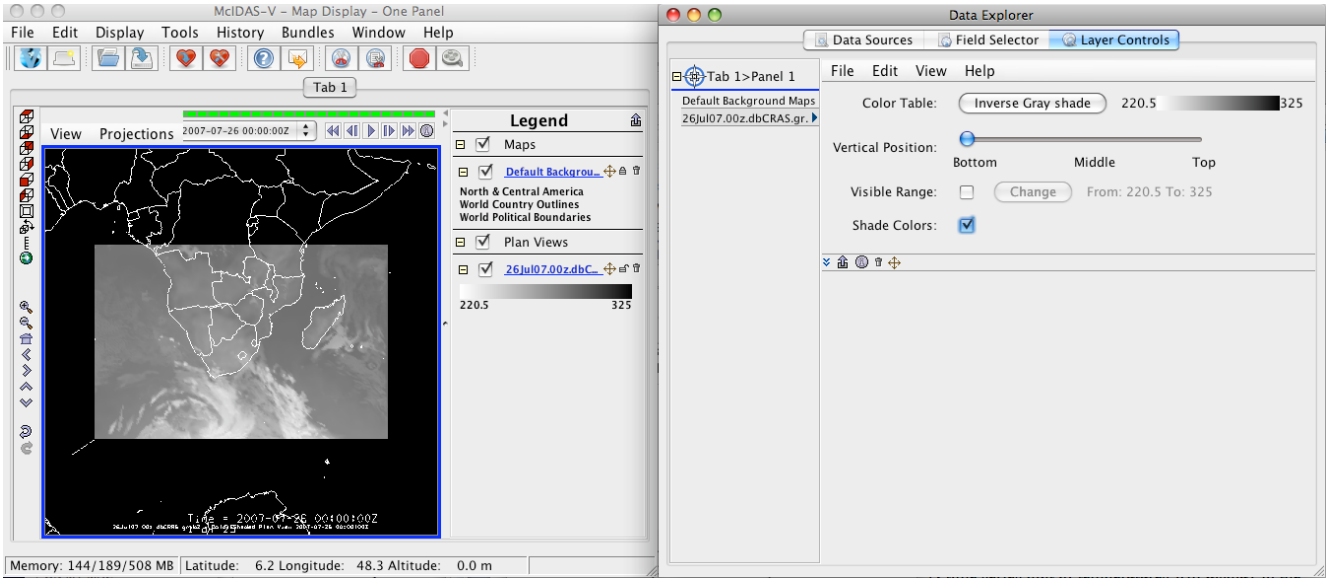

Figure 15. Screen capture of a McIDAS-V display of DBCRAS forecast 11 micron brightness temperatures from 00 UTC, 26 July 2007.

. Start McIDAS-V by clicking on the V icon on your desktop. McIDAS-V is freely distributed software (http://www.ssec.wisc.edu/mcidas/software/v/version-1.0beta1.html) that can quickly load and animate the native grib2 DBCRAS output files. Once you start up McV, 3 windows will open. A McIDAS-V ***Help Tips window***, a ***Data Explorer Window*** and a ***Main window with Map Display***. Load in an output DBCRAS model run file from 00 UTC, 26 July 2007, by going to the Data Explorer window, selecting ***General -> Files/Directories*** from the left set of choices. Select the grib2 file ***26Jul07.00z.dbCRAS.grib2*** from the directory tree, and then choose ***Add Source*** at the bottom of the window. A new window should open with ***3D grid*** and ***2D grid*** listed under ***Fields***. These are all of the fields that can be displayed from the DBCRAS output file. Expand the 2D grid selection by clicking on the arrow next too it, and then do the same for the ***Short_wave_Radiation*** header. Select

Brightness temperature @ cloud_tops

This will cause a list to appear on the right under ***Displays***. Select ***Color-Shaded Plan View*** under ***Plan Views***, and then choose the ***Create Display*** button at the bottom. Once you do this, an image should appear in the Map Display (see Figure 15). Choose the play button at the top of the display to show the whole 25 image loop. You have displayed a 3 day forecast of 11 micron brightness temperatures. You can zoom in on the display by using ***Shift+right mouse scroll*** or ***Shift+left mouse*** where you can outline a region of interest. You can go back to the original display by clicking on the house icon in the left navigation bar. Change the enhancement on the image by going back to the ***Data Explorer*** window ***Layer Controls tab***, and clicking on the ***Color Table: default*** button and follow the dropdown to ***->Basic->Inverse Gray shade.*** You can make the gray shades smoother by choosing the ***Shade Colors*** box in the ***Data Explorer->Layer Controls*** tab. Describe some basic information that can be acquired through the animation. From what direction are the clouds coming from through this period. Does this imply warming or cooling through the 72 hours? Where are the coldest clouds? How can you tell when the forecast time is day or night from the loop?

b). Now overlay the forecast precipitation into the loop. Do this by going back to the ***Data Explorer->Field Selector*** tab and choosing ***Moisture->Total precipitation@surface***. Choose ***Color-Filled Contour Plan View*** under ***Displays*** and then ***Create Display***. In the Map Display, you should see the precipitation fields overlaid on the forecast satellite imagery. Is there a relationship between precipitation and the coldest cloud tops? How many waves of precipitation affect the Cape Town region during this 72 hour period?

c). Now overlay the pressure reduced to mean sea level. From the ***Data Explorer->Field Selector*** tab, choose ***Mass->Pressure reduced to MSL@ms***l and then ***Contour Plan View*** from the ***Plan Views*** under ***Display***. After choosing this, select ***Create Display***. How many low pressure systems affect South Africa during this 72 hour time period? Is there a relationship between the surface pressure, precipitation and 11 micron brightness temperatures? There are many fields at all vertical levels that can be plotted.

d). Now add forecast wind fields to the display. Under the ***Field Selector tab->3D grid->Momentum->Derived->Flow Vectors (from U-component_of_wind & V-component_of_wind)*** and then under ***Displays*** choose ***Wind Barb Plan View*** and Create Display. The screen should be filled with wind barbs. Under ***Layer Crontrols->Skip: XY*** change the value from 0 to 5 to declutter the image. This will then display the wind for every 5th grid point. Wind barbs show the direction and speed of the wind where one wind flag=50 knots (1 knot = .51 m/s), one barb = 10 knots and one half barb = 5 knots. The direction of the wind flag shows the direction that the wind is coming from. Is there a relationship between winds and pressure? Can you see a relationship between wind speed/direction, orography and precipitation? Save the Display as an animated gif. From the Map Display – One Panel, to the left of the loop controls in the main display window, select ***View->Capture->Movie***. A ***Movie Capture*** window will appear, where you can save individual frames or the entire animation. Select the ***Time Animation*** button. When you click on this button, McIDAS-V will start saving each image in the loop. This will take a few seconds. When it is finished loading them into memory, a new ***Save*** window will pop up. Name your animation and save it as an animated gif (File Format: Animated GIF). Start up Power Point and copy and display the animation.

d). Delete some of the displays that you have created so far by clicking on the trash can icons in the Display window under ***Legends*** next to the 2 Plan Views of Pressure and Precipitation and the Flow Display wind barbs. This should leave the display showing only the forecast satellite data. Then right click on ***Memory:*** at the bottom of the Map Display Window, and choose ***Clear Memory & Cache***. This will clean out the unused memory.

e)

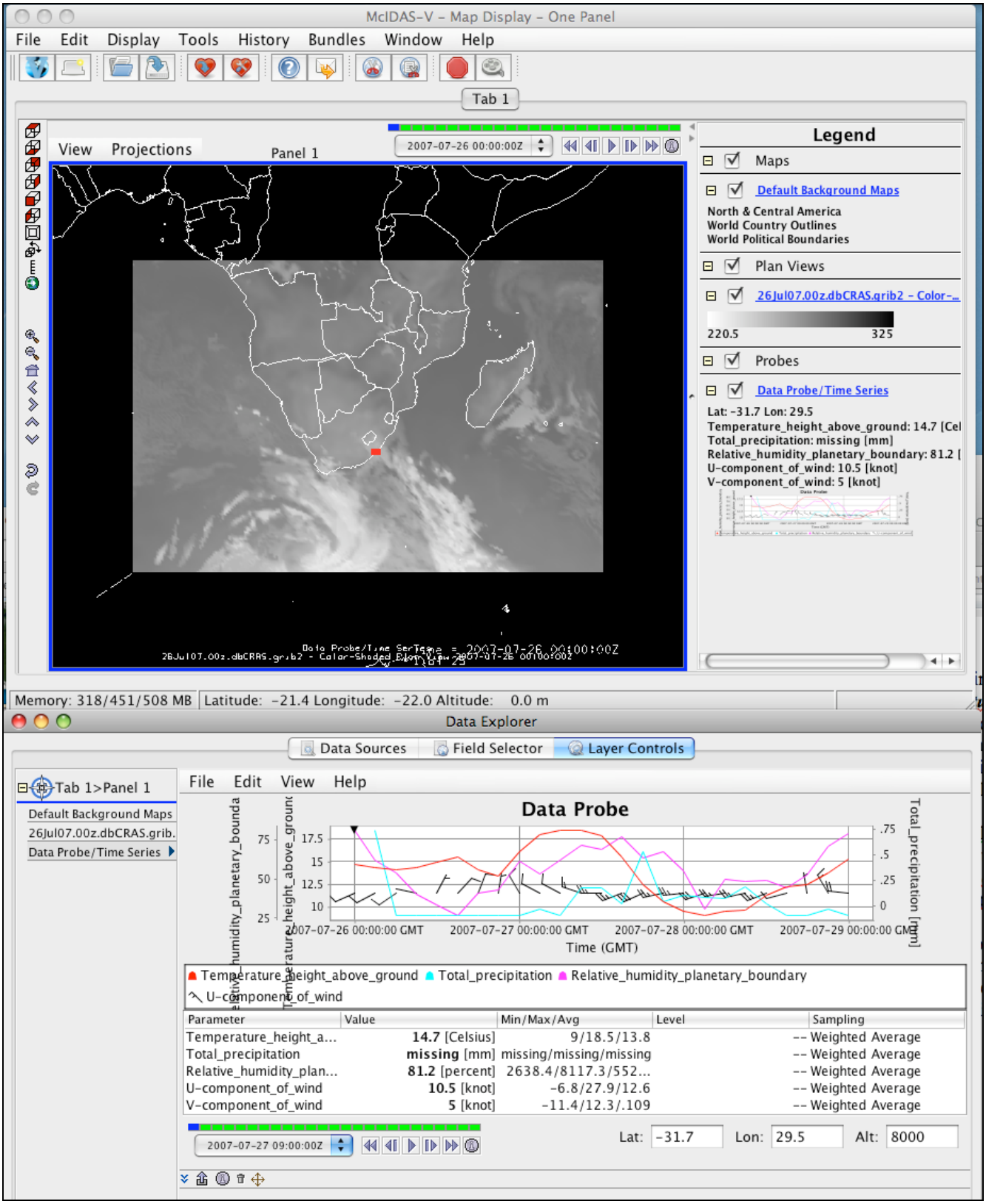

Figure 16. Screen capture of McIDAS-V display of a DBCRAS forecast grib2 time series from 00UTC, 27 July 2007.

. Now we will create a time series of values for a given point. From the Data Explorer choose ***2D->Temperature->Temperature@height_above_ground***, then from under Displays, select ***Data Probe/Time Series*** followed by ***Create Display***. A 72 hour time series plot of temperatures will display in the Data Explorer window for the location shown by the blue box in the Map Display. You can change the location of the display around by left clicking on the box and dragging the point around. Notice how the values change as you move. Now add moisture, precipitation and winds to the time series by selecting ***Edit->Add Parameter*** in the data explorer window. A new Field Selector window will open for you to choose from. Select ***Moisture->Total preciptaion @ surface*** and then ***Add Selected>>.*** Next add relative humidity to the diagram by choosing ***2D grid->Moisture->Relative humidity@planetary_boundary*** and ***Add Selected>>.*** Finally, add wind fields to the time series (***3D grid->Momentum->U-component of wind@pressure,*** then select ***Level->100000Pa*** then ***Add Selected>>***. Then do the same for the U-componenet of the wind). Once you have finished, click on ***OK*** at the bottom of the window. Look at your display. It should look like the screen capture in Figure 16. Move the time series display to different locations in the land. How much precipitation falls on Capetown. Can you tell when the cold front comes through? Move the cursor to the Johannesburg region. What time period would be most conducive for fires to begin or to continue?

f). Describe how this NWP model might help you in your work. For example, the forecast wind and precipitation fields can help in determining aerosol transport. The forecast satellite imagery conveys information about the atmosphere in 3 dimensions, providing information that would normally have to be gleaned from looking at maps of meteorological fields at many levels.